Subtract Set-4

Name _____

Class _____

School Name _____

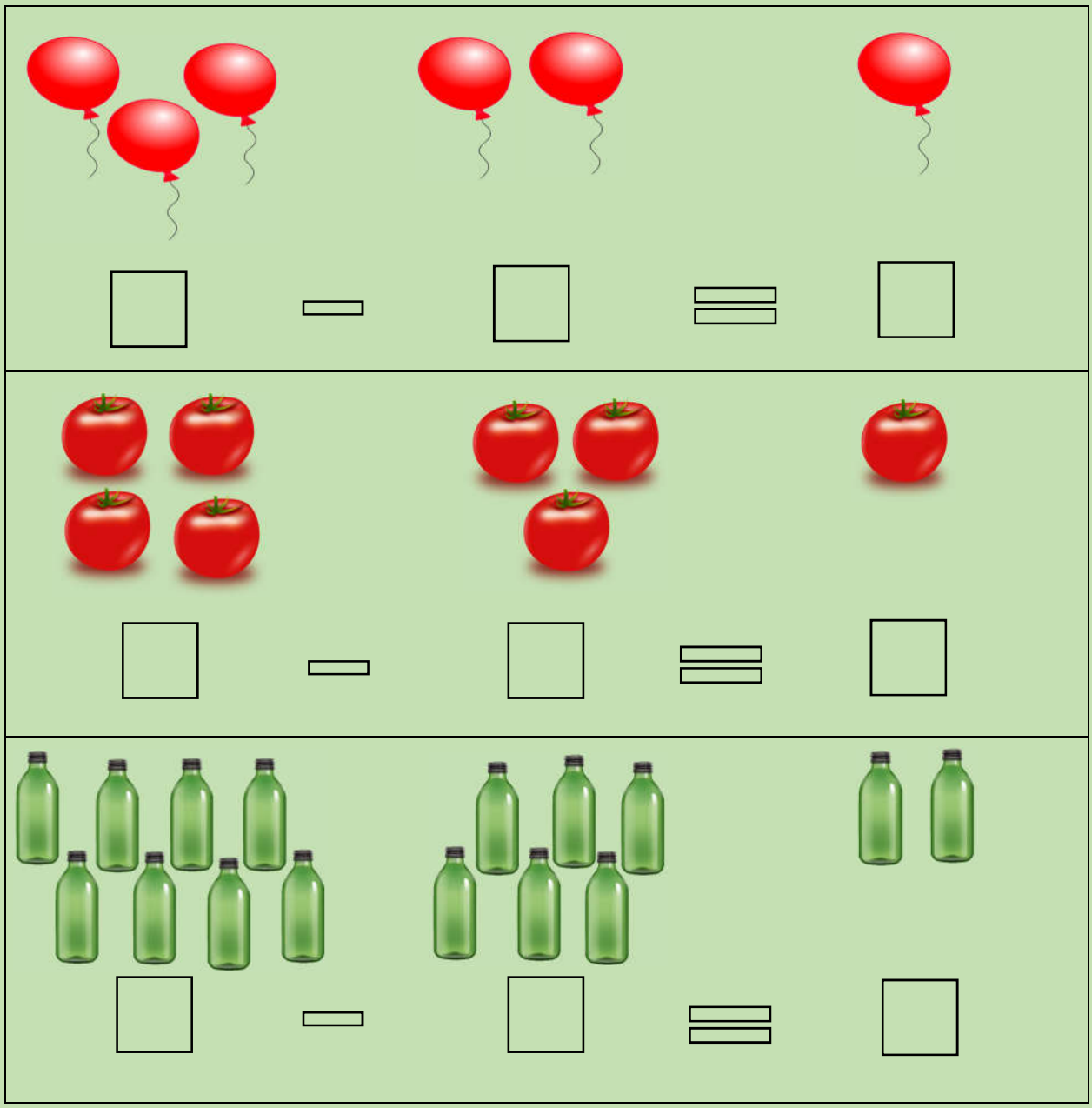

Fill missing boxes.

© 2020 by www.gowithquiz.com All right reserved.