Addition Set-4

Name _____

Class _____

School Name _____

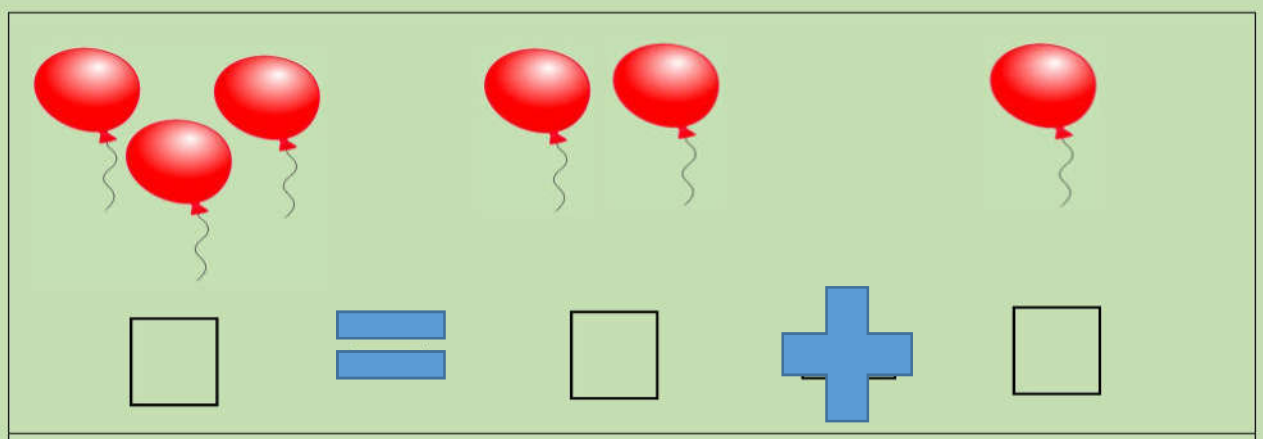

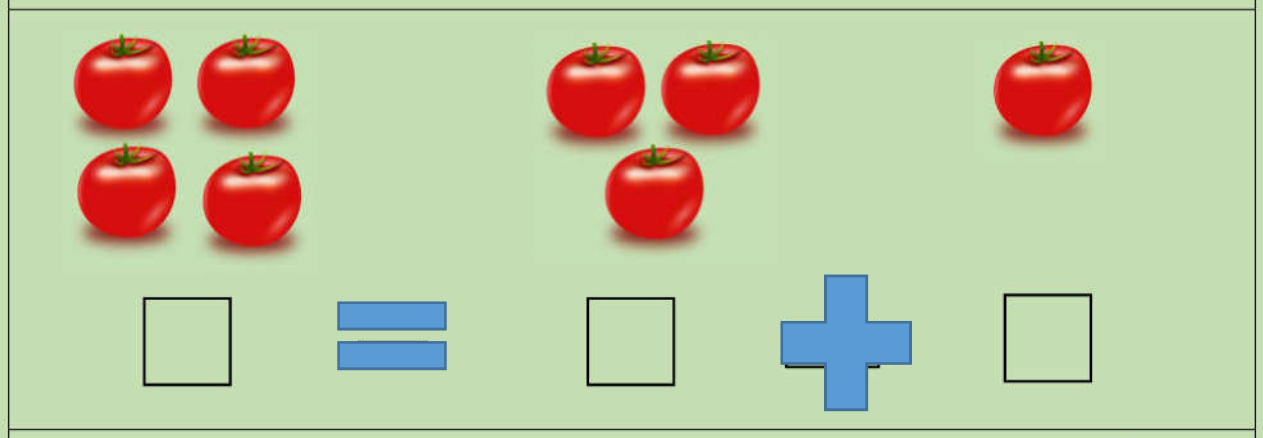

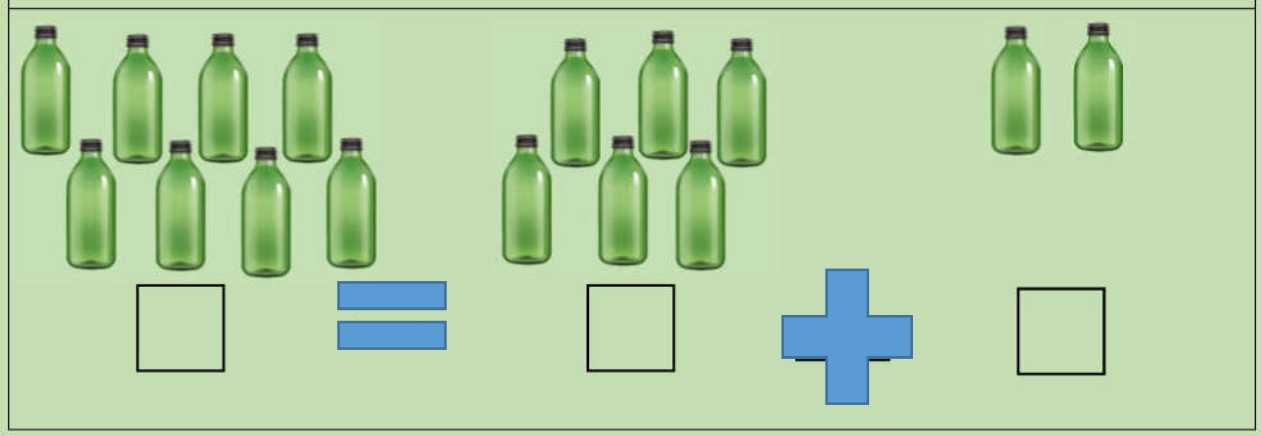

Add two right objects and write result in left box.

© 2020 by www.gowithquiz.com All right reserved.