School Name _____

Name _____ Class _____

Data Handling (Count the fruits)

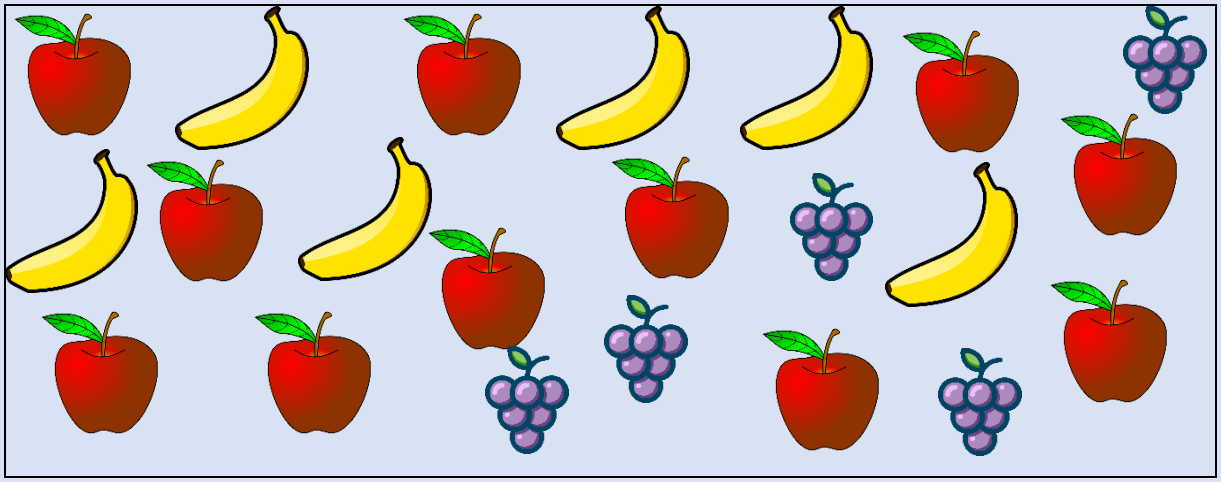

a) Complete the following table

Fruits	Number
Apple	
Banana	
Grapes	

b) Name the fruit

1) that occurs the most _____

2) that occurs the least _____

All right reserved © www.gowithquiz.com